Singapore Math with Teacher Charlotte

P3 Singapore Math

Time- Short answer questions with timelines

Name: _____ Date: _____

What Time Is It?

Practice finding the time before and after!

****Note: Refer to worksheet entitled " Drawing of Timelines" on how to draw timelines for each question.**

Instructions:

For each question, draw a timeline and write the correct time in the blanks below. Do not forget to include a.m. or p.m. in each of the timings.

1. Mia starts reading at 11.45 a.m. She reads for 15 minutes. What time does she stop reading?

Answer: _____

2. A cooking class begins at 1.30 p.m. It lasts for 20 minutes. What time does it end?

Answer: _____

3. Josh has piano lessons at 11.00 a.m. for 1 hour and 15 minutes.
What time does he finish?

Answer: _____

4. The bus leaves the bus station at 2.45 p.m. It takes 1 hour 20 minutes to reach our destination.
What time will we reach our destination?

Answer: _____

5. A movie starts at 3.50 p.m. and ends 1 hour 45 minutes later.
What time does it end?

Answer: _____

6. Your dental appointment is at 3.30 p.m., but you must come 15 minutes early.
What time should you arrive?

Answer: _____

7. School ends at 3.30 p.m.
What time is it 40 minutes before that?

Answer: _____

8. You are watching the clock. It shows 5.30 p.m.
Suddenly, you go back in time by 1h 50 minutes.
What time is it now?

Answer: _____

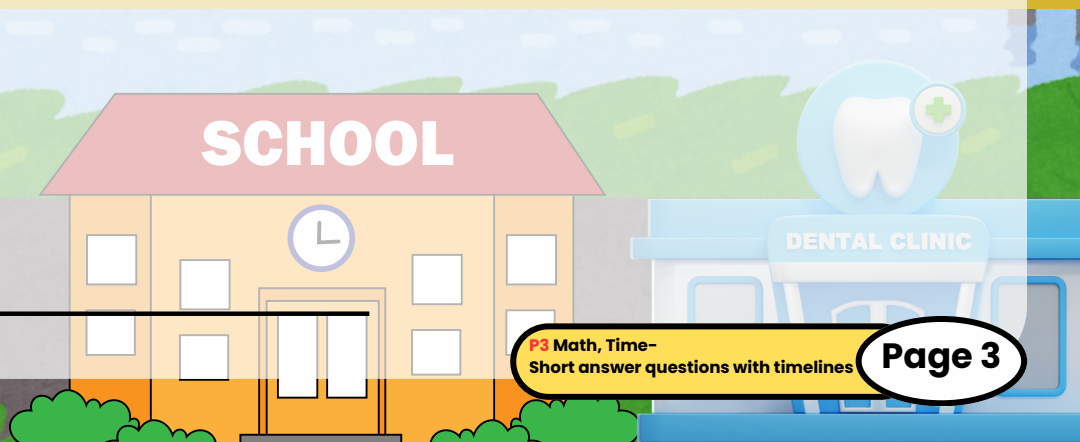

Singapore Math with Teacher Charlotte

ADVENTURE AT CAMP BRIGHTWOOD!

Join Ella, Kai, and Max on their day at camp! Help them plan their activities by solving the time problems below.

1. At Camp Brightwood, morning games start at 9.00 a.m.
Ella plays for 1 hour and 35 minutes.
What time do the games end?

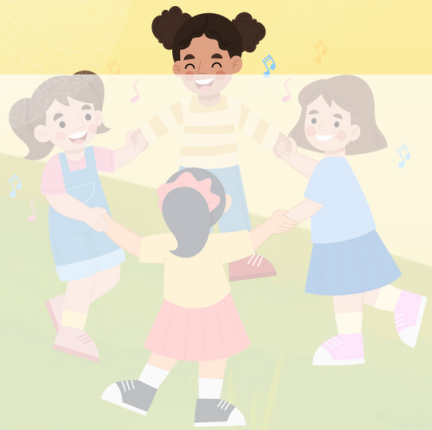

Answer: _____

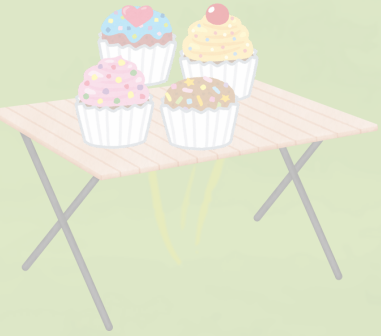

2. Kai helps bake cupcakes. It takes 45 minutes to finish baking. He needs to finish baking them at 11.15 a.m.
What time does he need to start baking?

Answer: _____

3. After eating lunch, Max goes on a nature walk that lasts 1 hour 20 minutes. He intends to return to camp at 2.10p.m.
What time does he need to start the nature walk?

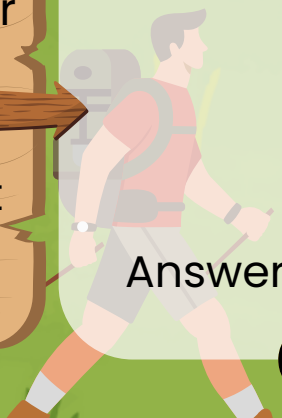

Answer: _____

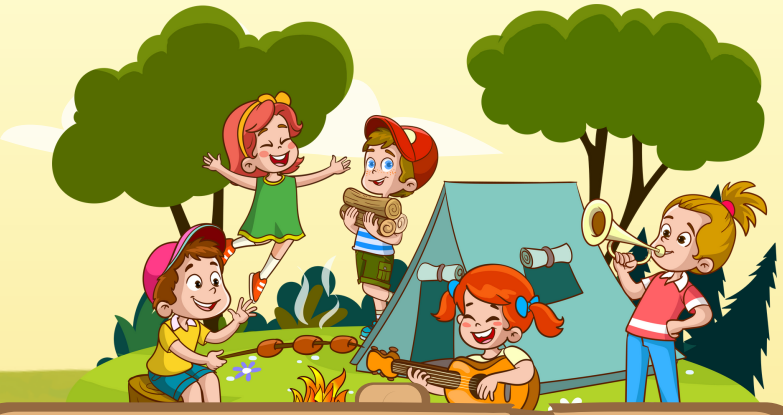

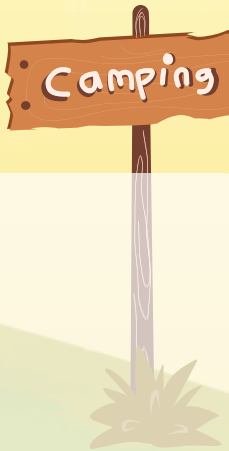

4.

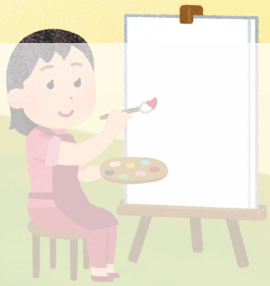

Ella starts painting 1 hour 45 minutes before Max should return to camp.
What time does she start her artwork?

Answer: _____

5.

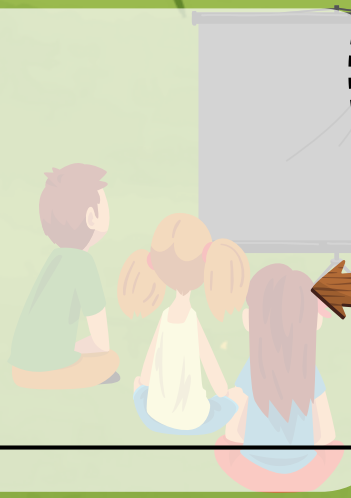

The campers gather for a movie that begins at 4.10 p.m. and lasts 1 hour 30 minutes.
What time does the movie end?

Answer: _____

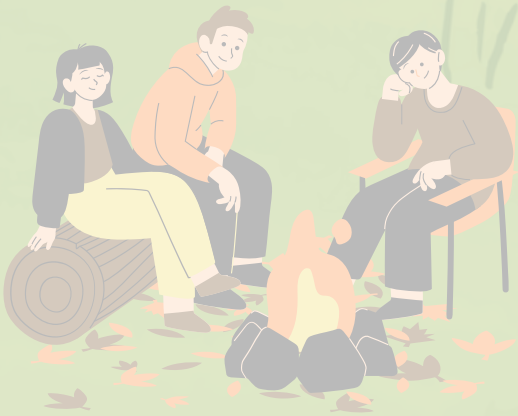

BONUS:
The campfire starts 1 hour 50 minutes after the movie ends.
What time does the campfire start?

Answer: _____

ANSWER KEY

1.

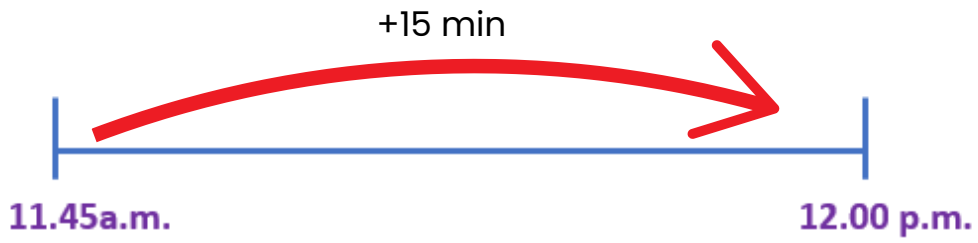

Mia starts reading at 11.45 a.m. She reads for 15 minutes. What time does she stop reading?

Answer: 12.00p.m

2.

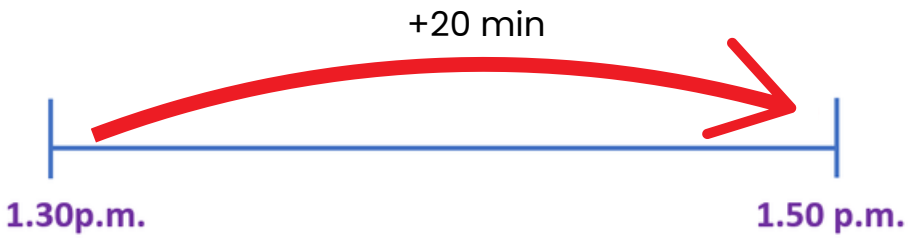

A cooking class begins at 1.30 p.m. It lasts for 20 minutes. What time does it end?

Answer: 1.50p.m.

3.

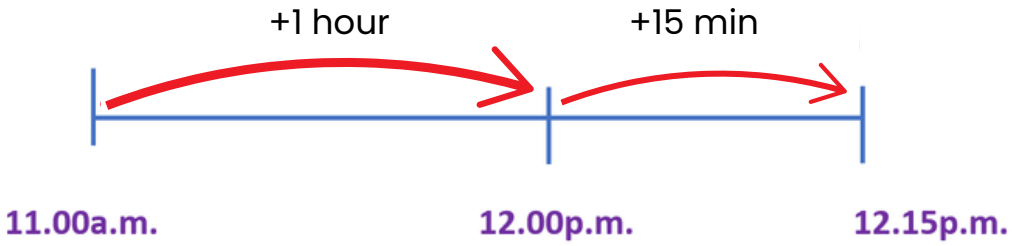

Josh has piano lessons at 11.00 a.m. for 1 hour and 15 minutes. What time does he finish?

Answer: 12.15p.m.

ANSWER KEY

4.

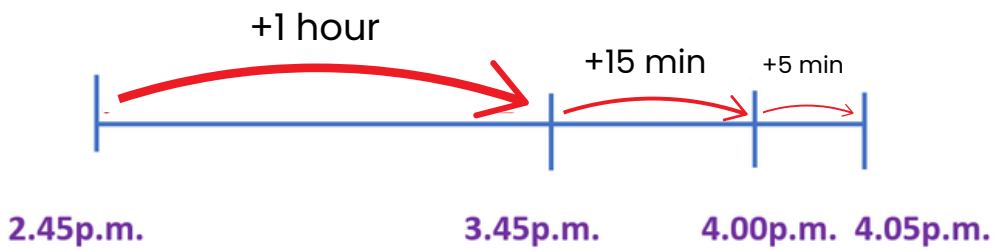

The bus leaves the bus station at 2.45 p.m. It takes 1 hour 20 minutes to reach our destination.
What time will we reach our destination?

Answer: 4.05p.m.

5.

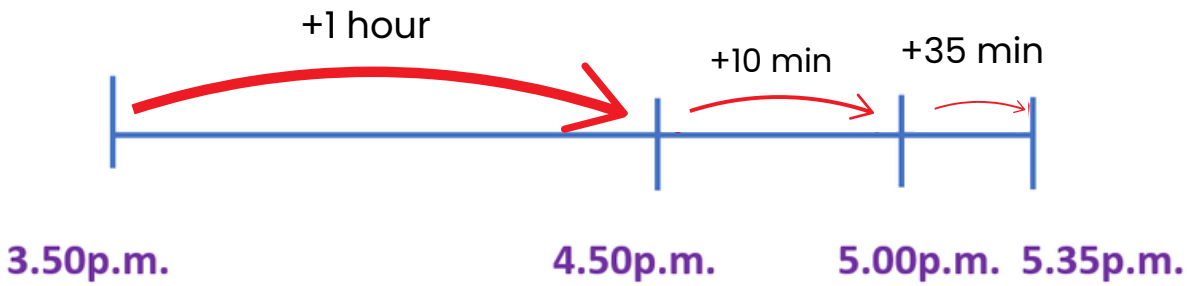

A movie starts at 3.50 p.m. and ends 1 hour 45 minutes later.
What time does it end?

Answer: 5.35p.m.

6.

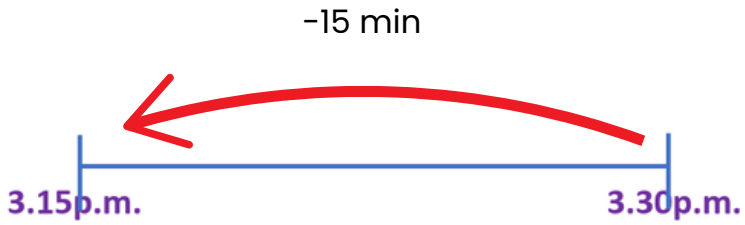

Your dental appointment is at 3.30 p.m., but you must come 15 minutes early.
What time should you arrive?

Answer: 3.15p.m.

ANSWER KEY

7.

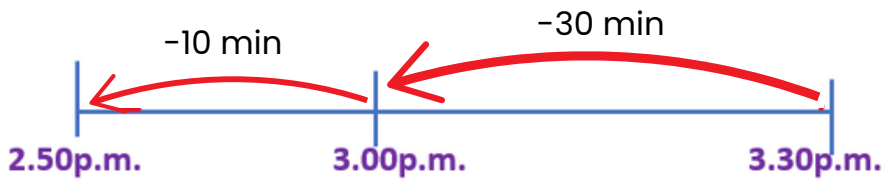

School ends at 3.30 p.m. What time is it 40 minutes before that?

Answer: 2.50p.m.

8.

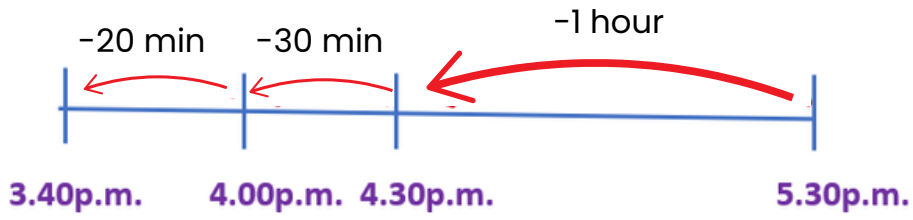

You are watching the clock. It shows 5.30 p.m. Suddenly, you go back in time by 1h 50 minutes. What time is it now?

Answer: 3.40p.m.

Adventure at Camp Brightwood!

Join Ella, Kai, and Max on their day at camp! Help them plan their activities by solving the time problems below.

1.

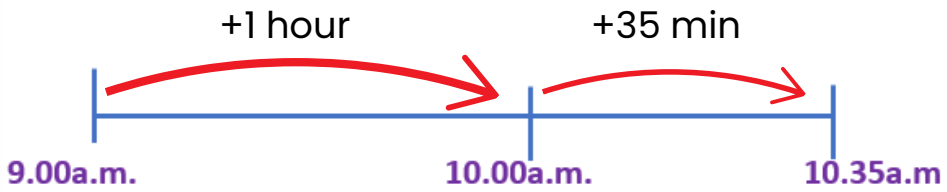

At Camp Brightwood, morning games start at 9.00 a.m.
Ella plays for 1 hour and 35 minutes.
What time do the games end?

Answer: 10.35a.m.

ANSWER KEY

2.

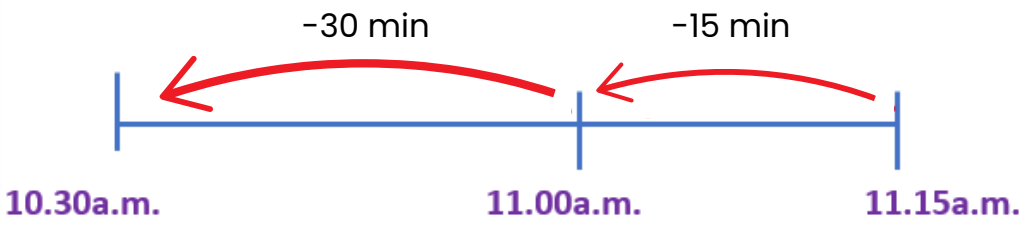

Kai helps bake cupcakes. It takes 45 minutes to finish baking.
He needs to finish baking them at 11.15 a.m.
What time does he need to start baking?

Answer: 10.30a.m.

3.

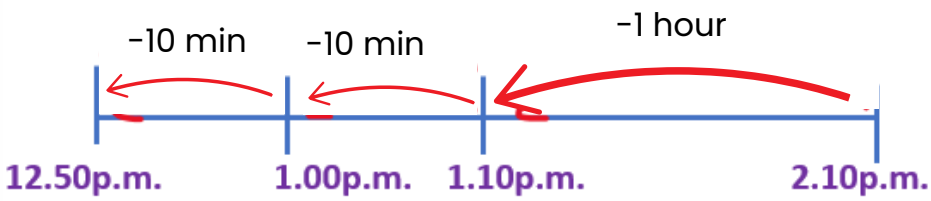

After eating lunch, Max goes on a nature walk that lasts 1 hour 20 minutes. He intends to return to camp at 2.10p.m.
What time does he need to start the nature walk?

Answer: 12.50p.m.

4.

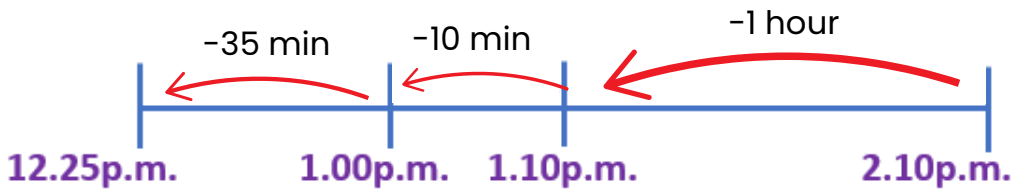

Ella starts painting 1 hour 45 minutes before Max should return to camp.
What time does she start her artwork?

Answer: 12.25p.m.

ANSWER KEY

5.

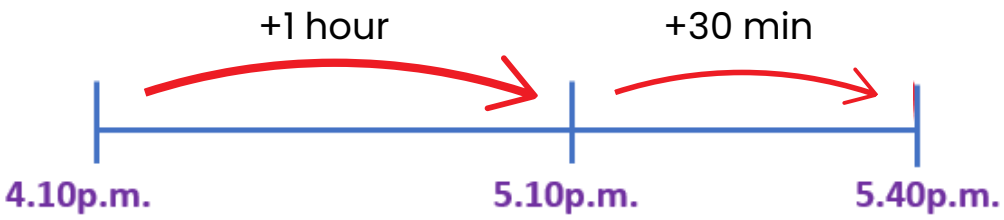

The campers gather for a movie that begins at 4.10 p.m. and lasts 1 hour 30 minutes. What time does the movie end?

Answer: 5.40p.m.

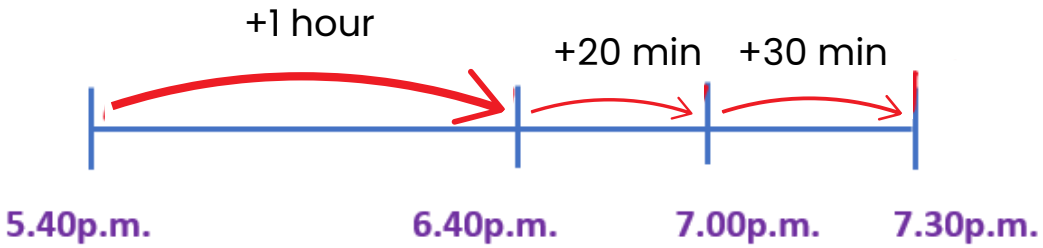

BONUS 🎉
The campfire starts 1 hour 50 minutes after the movie ends.
What time does the campfire start?

Answer: 7.30p.m.